CHARTS

KS1 – 2003 Paper 1

1.

11

Weather chart

	morning	afternoon
Monday	☀	☁
Tuesday	☁	☁
Wednesday	☀	☁
Thursday	☀	☀
Friday	☀	☁

How many **mornings** were sunny ☀ ? _____ mornings

KS1 – 2004 Paper 1

2.

18 Some children made a chart.

The fruit we like best

☺ stands for → **1** child

apple	☺ ☺
orange	☺ ☺ ☺
banana	☺ ☺ ☺ ☺ ☺ ☺ ☺
pear	☺ ☺ ☺ ☺ ☺

How many **more** children chose pears than apples?

children

3.

24 The tally chart shows the number of children in each class.

Class	Tally	Total
Class 1	𝍸 𝍸	10
Class 2	𝍸 𝍸 𝍸 𝍸 ||	22
Class 3		13
Class 4	𝍸 𝍸 𝍸 ||	17

The tally for Class 3 is covered up.

Complete the tally for Class 3

KS1 – 2005 Paper 1

4.

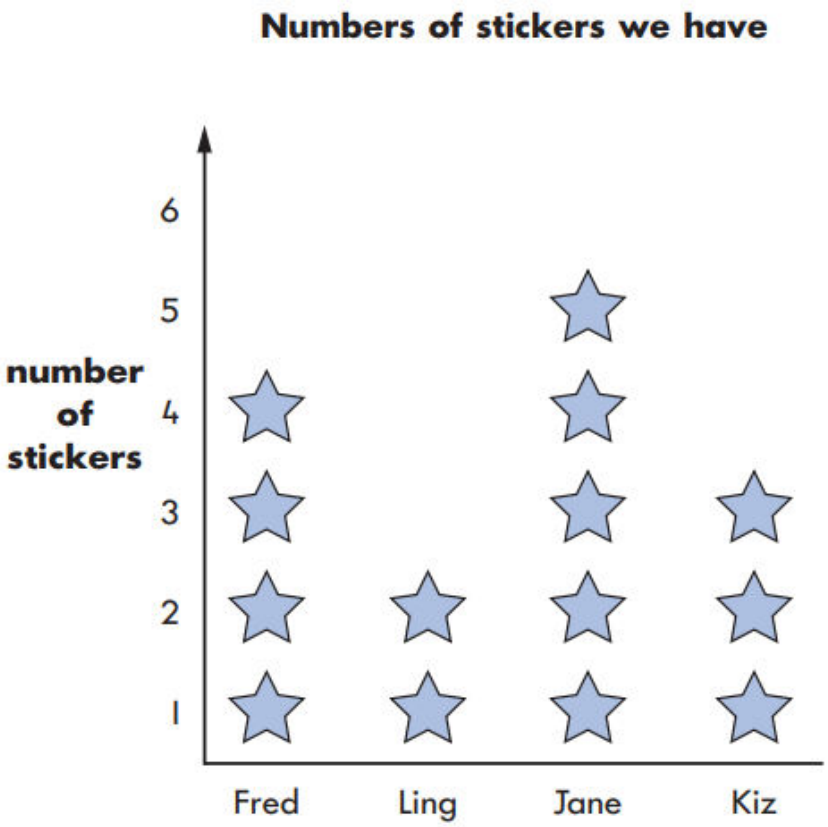

Look at the chart.

How many stickers does Ling have? _____ stickers

5.

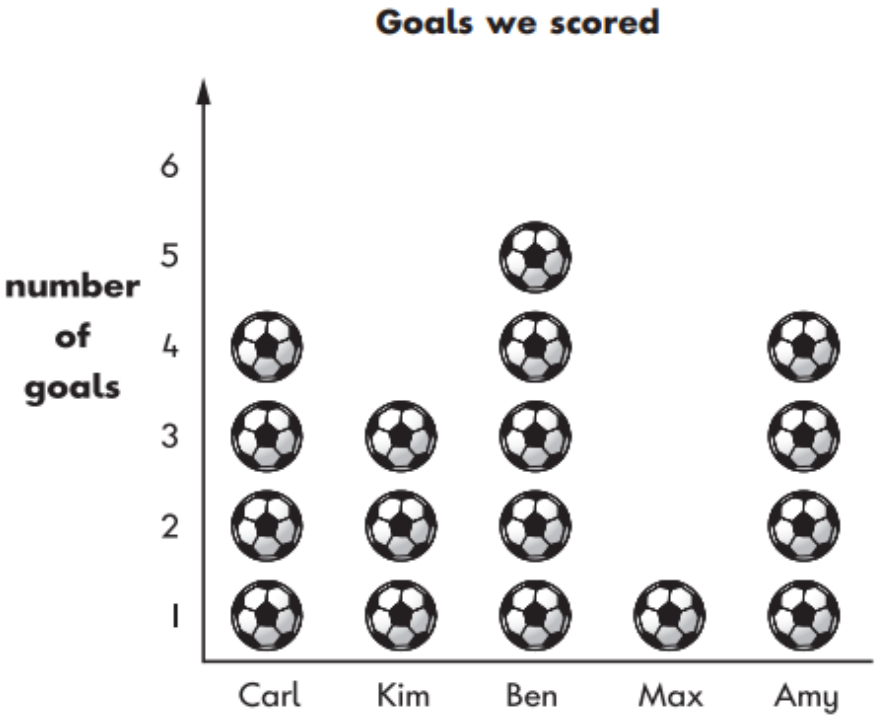

5 Look at the chart.

Which children scored the **same** number of goals?

_____ and _____

6.

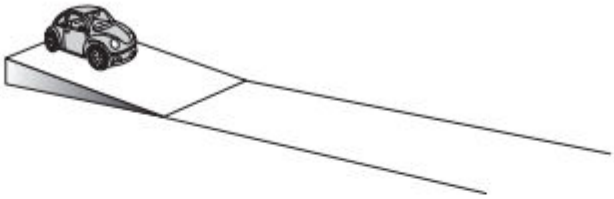

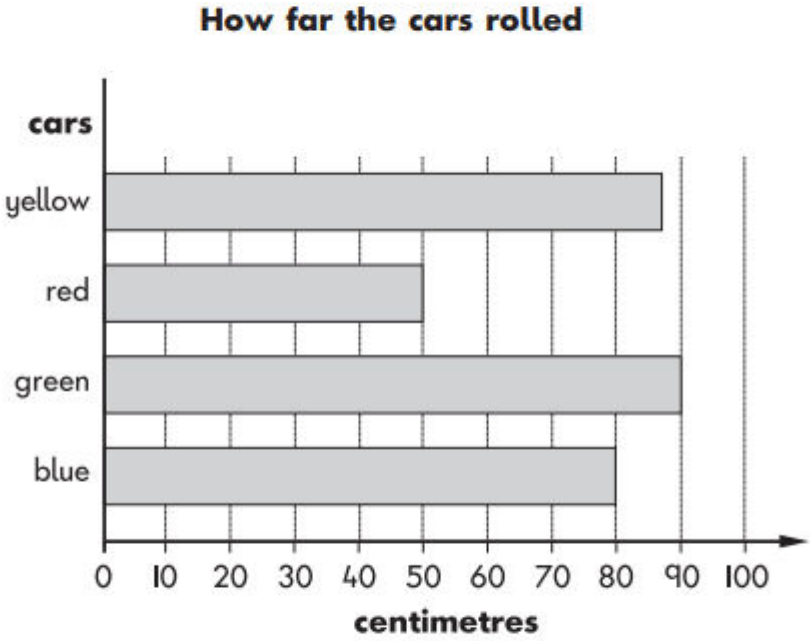

18 Some children rolled toy cars down a slope.

a How far did the **blue** car roll? cm

b How much further did the **green** car roll than the **red** car?

cm

KS1 – 2005 Paper 2

7.

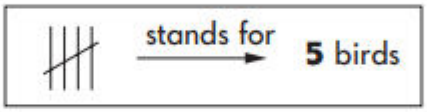

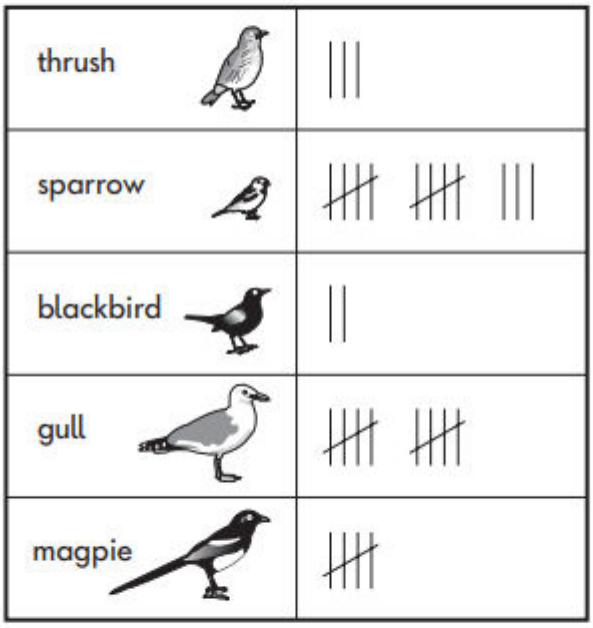

16 Jane made a tally chart.

Birds I saw

How many **more** gulls than blackbirds did she see? _____ gulls

KS1 – 2007 Paper 2

8.

12 Some children counted the number of books and CDs at home.

	Books	CDs
Jim	72	52
Ryan	21	49
Lucy	62	32
Dan	48	48
Sara	28	56

a Two children have **fewer** CDs than books.

_____ and _____

b Who has **twice** as many CDs as books? _____

KS1 – 2016 Paper – Reasoning (Second)

9.

10 Ben makes a tally chart of his toys.

Toys in my box	Tally
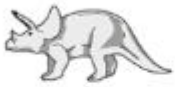	III
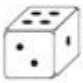	II
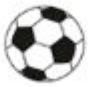	~~IIII~~ I
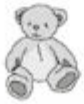	I

Tick **one** box below that shows all of Ben's toys.

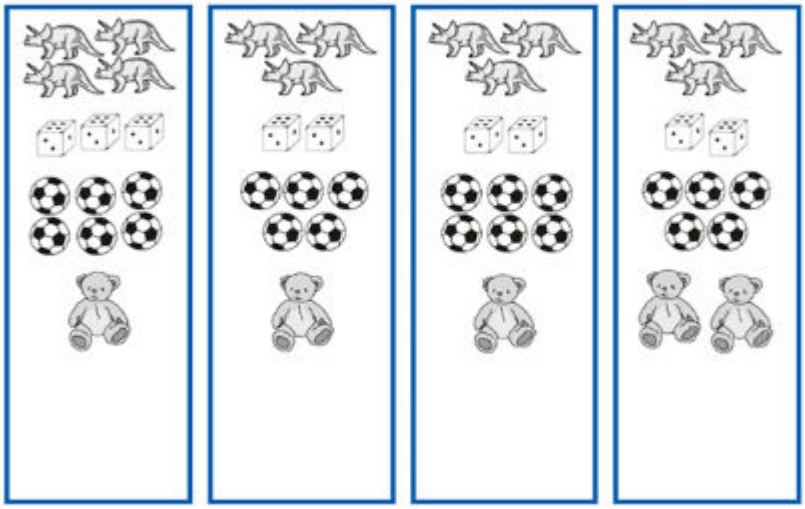

1 mark

KS1 – 2017 Paper – Reasoning

10.

10

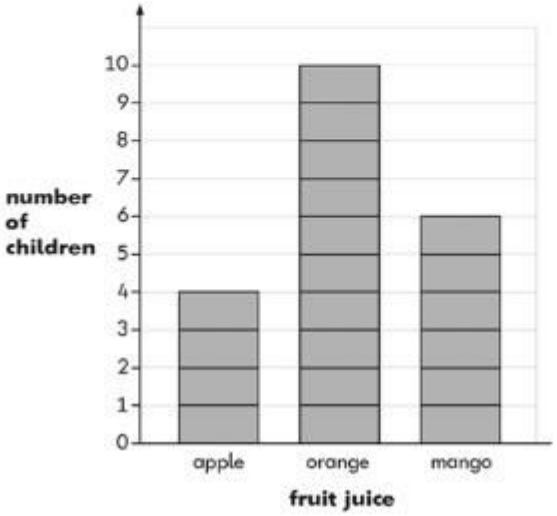

20 children choose their favourite fruit juice.

The chart shows the results.

(a) How many **more** children choose orange than apple?

children

1 mark

(b) Another boy joins the group.

He chooses **mango** juice.

Add this information to the chart.

1 mark

KS1 – 2018 Paper – Reasoning

11.

14

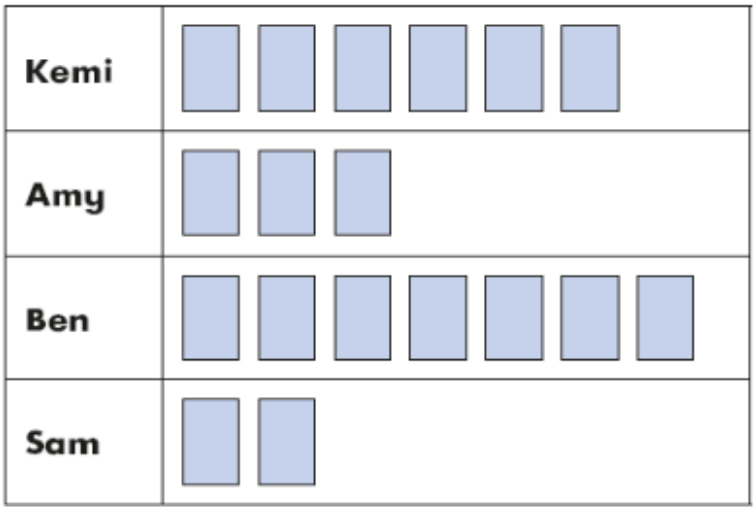

The chart shows the number of stickers four children have.

Kemi has more stickers than Sam.

How many **more**?

1 mark

KS1 – 2019 Paper – Reasoning

12.

22

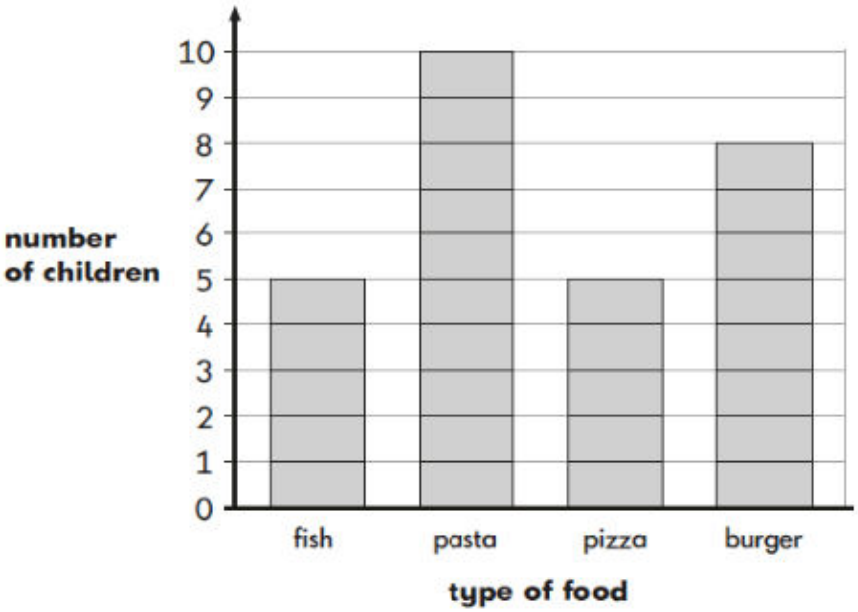

This chart shows what class 2 ate for lunch today.

Fewer children ate pizza than burger.

How many fewer?

children

1 mark